Name _____ Date _____Period _____

Constructions in a Circle Worksheet

Using a compass and straightedge, construct a hexagon inscribed in a circle.

1.

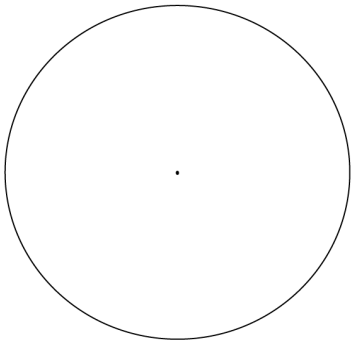

2.

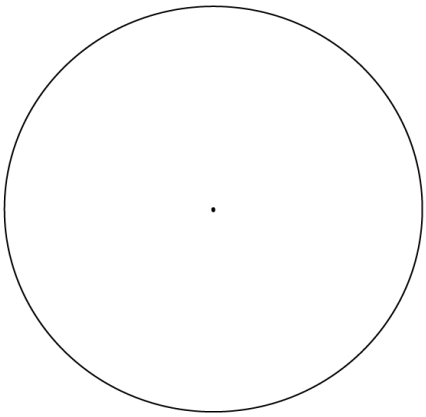

Using a compass and straightedge, construct an equilateral triangle inscribed in a circle.

3.

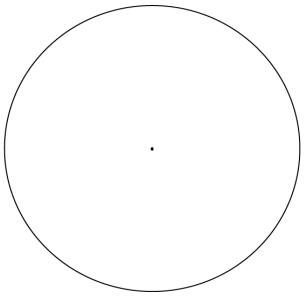

4.

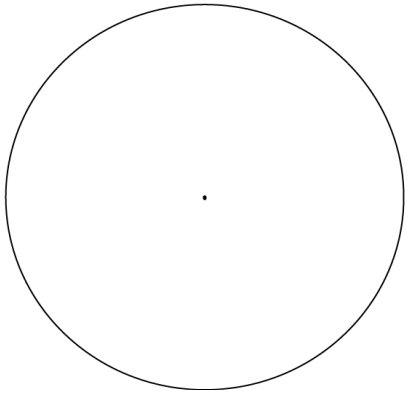

Using a compass and straightedge, construct a square inscribed in a circle.

5.

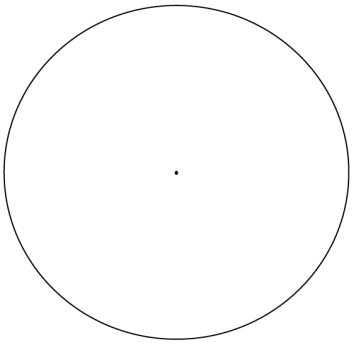

6.

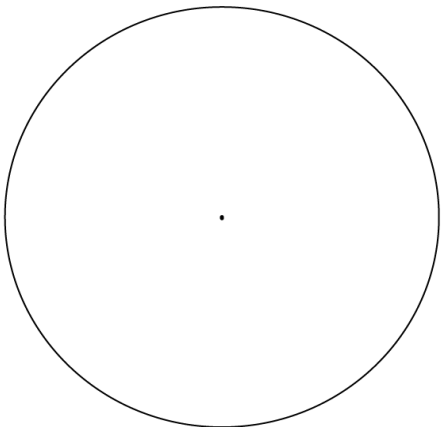